VAAP

Virginia Alternate Assessment Program

Practice Items

Grade 5

Science

Examiner's Copy
and
Student Materials

Virginia Department of Education

Copyright © 2022 by the Commonwealth of Virginia, Virginia Department of Education, P.O. Box 2120, Richmond, Virginia 23218-2120. All rights reserved. Except as permitted by law, this material may not be reproduced or used in any form or by any means, electronic or mechanical, including photocopying or recording, or by any information storage or retrieval system, without written permission from the copyright owner. Send all written requests to the Virginia Department of Education at the above address or by email to: Student_Assessment@doe.virginia.gov.

Printed in the United States of America.

Item 1

Here is a bicycle wheel. (Point to student materials.) What shape is this bicycle wheel? circle, square, or triangle

Option: A	B	C	*Student Response*
circle	square	triangle	

Item 2

Here are three living things. (Point to student materials.) Which is an animal? horse, mushroom, or tree

Option: A	B	C	*Student Response*
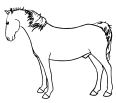 horse	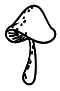 mushroom	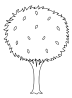 tree	

Item 3

This is a mouse. (Point to student materials.) Which does a mouse need to survive? rocks, water, or car

Option: A	B	C	*Student Response*
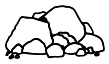 rocks	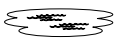 water	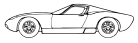 car	

Item 4

Here is a whale. (Point to student materials.) Where do whales live? mountain, desert, or ocean

Option: A	B	C	*Student Response*
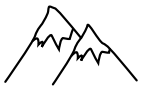 mountain	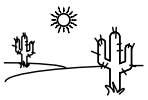 desert	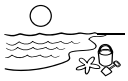 ocean	

Item 5

This is a dog. (Point to student materials.) Which keeps the dog warm? rain, sun, or moon

Option: A	B	C	*Student Response*
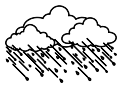 rain	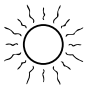 sun	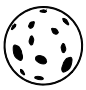 moon	

Item 6

Here are three pictures. (Point to student materials.) Which pollutes Earth? factory with smoke, recycle bin, or boy on skateboard

Option: A	B	C	*Student Response*
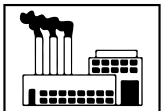 factory with smoke	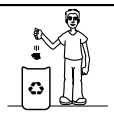 recycle bin	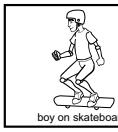 boy on skateboard	

Item 7

This is a tomato plant. (Point to student materials.) What would help the tomato plant grow? watering, swimming, or reading

Option:

A	*B*	*C*	*Student Response*
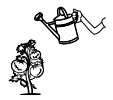 watering	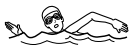 swimming	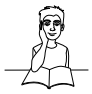 reading	

Item 8

Here are three objects. (Point to student materials.) Which of these objects uses electrical energy? ball, flower, or microwave

Option:

A	*B*	*C*	*Student Response*
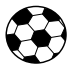 ball	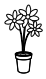 flower	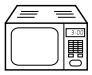 microwave	

Item 9

Here are three objects. (Point to student materials.) Which object makes the most sound when you use it? mug, phone, or notebook

Option:

A	*B*	*C*	*Student Response*
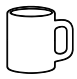 mug	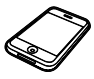 phone	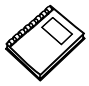 notebook	

Item 10

Sally has a flashlight, a pillow, and a fork. (Point to student materials.) Which object provides energy that helps Sally see at night? flashlight, pillow, or fork

Option:

A	*B*	*C*	*Student Response*
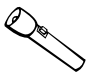 flashlight	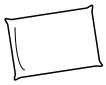 pillow	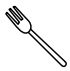 fork	

Item 11

Here are three objects. (Point to student materials.) A natural resource is something useful that we find in nature. Which of these is a natural resource? glasses, hammer, or trees

Option:

A	*B*	*C*	*Student Response*
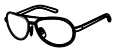 glasses	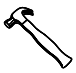 hammer	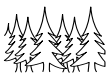 trees	

Item 12

Here are three objects. (Point to student materials.) Which object rolls when you push it? brick, ball, or feather

Option:

A	*B*	*C*	*Student Response*
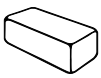 brick	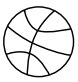 ball	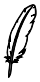 feather	

Item 1

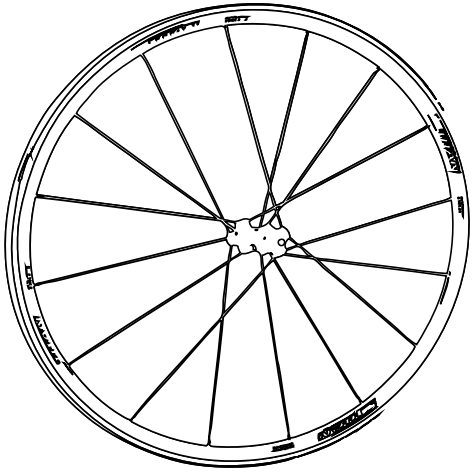

What shape is this bicycle wheel?

A	B	C
circle	square	triangle

Item 2

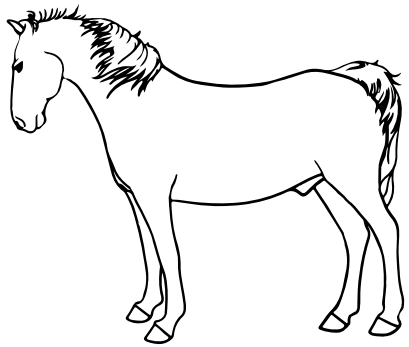

Which is an animal?

horse

A

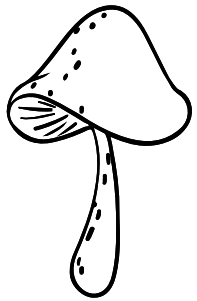

mushroom

B

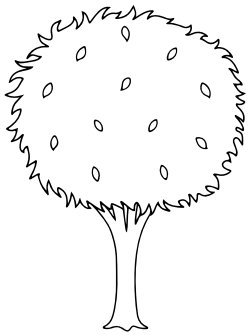

tree

C

Item 3

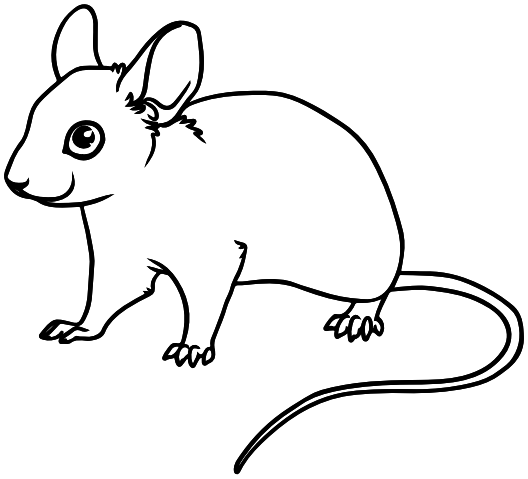

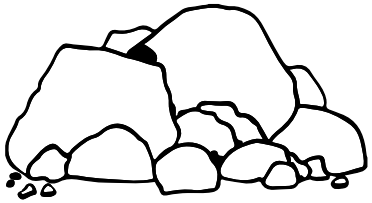

Which does a mouse need to survive?

rocks

A

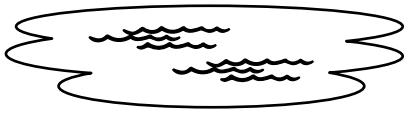

water

B

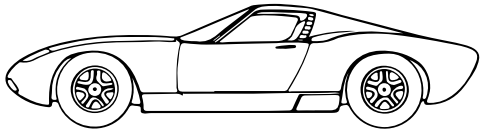

car

C

Item 4

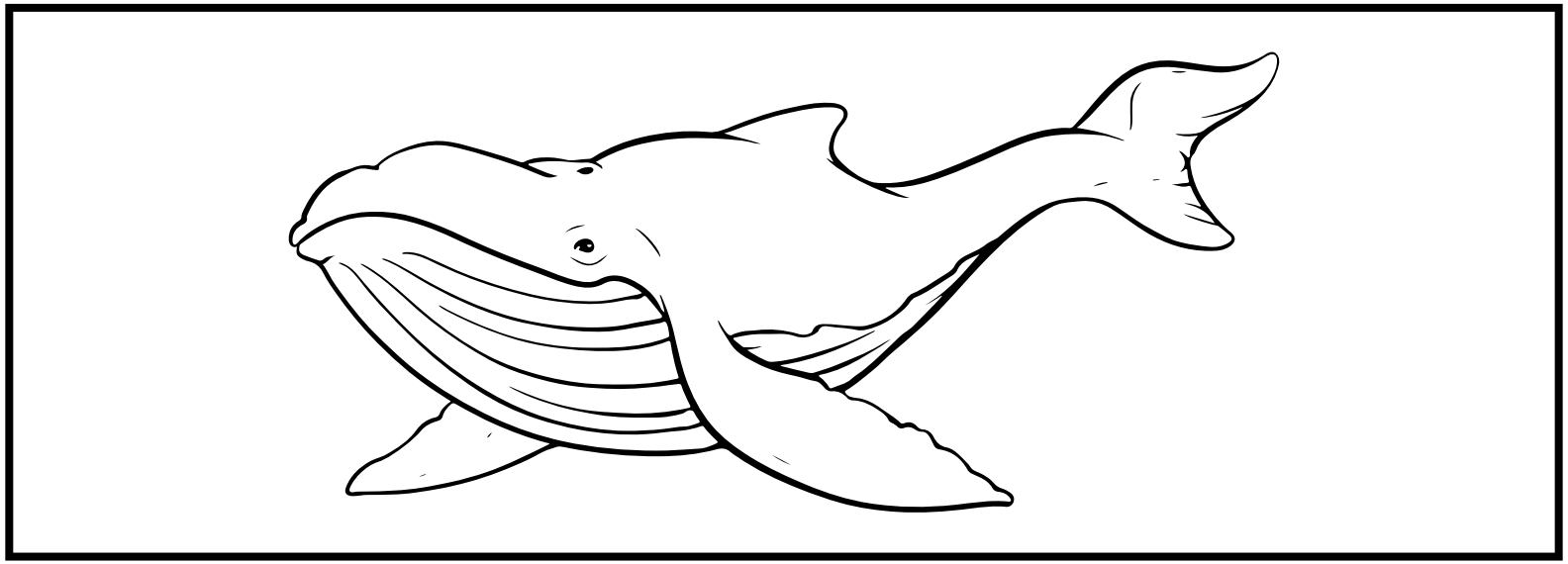

Where do whales live?

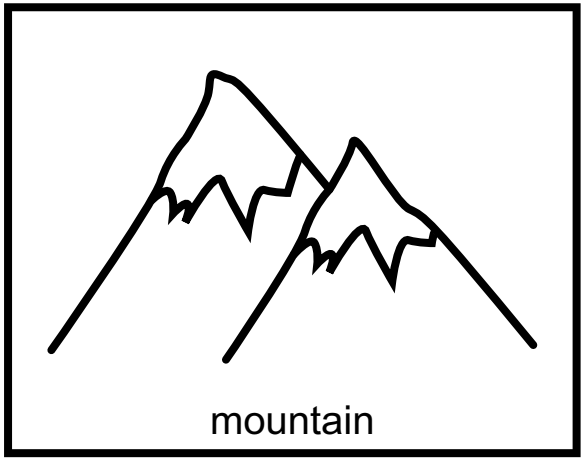

A

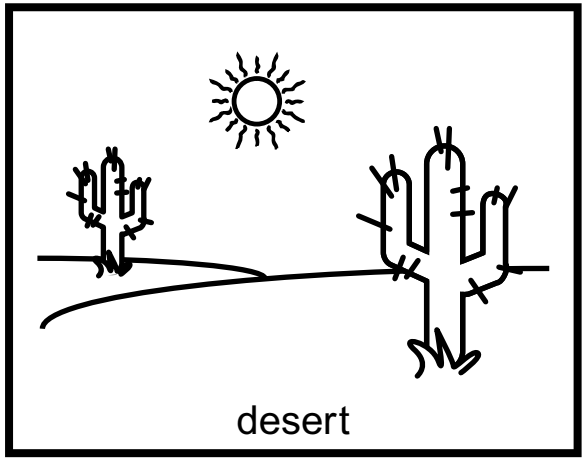

B

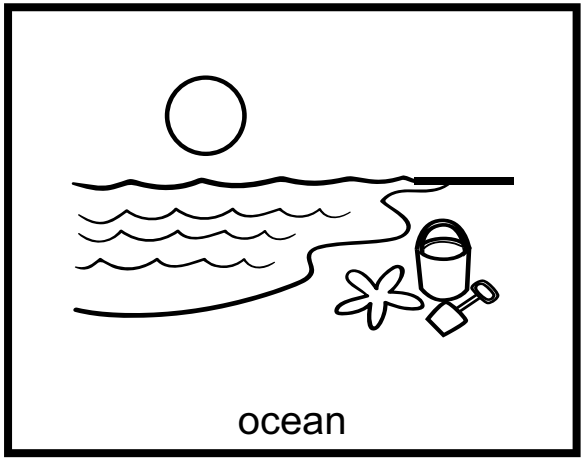

C

Item 5

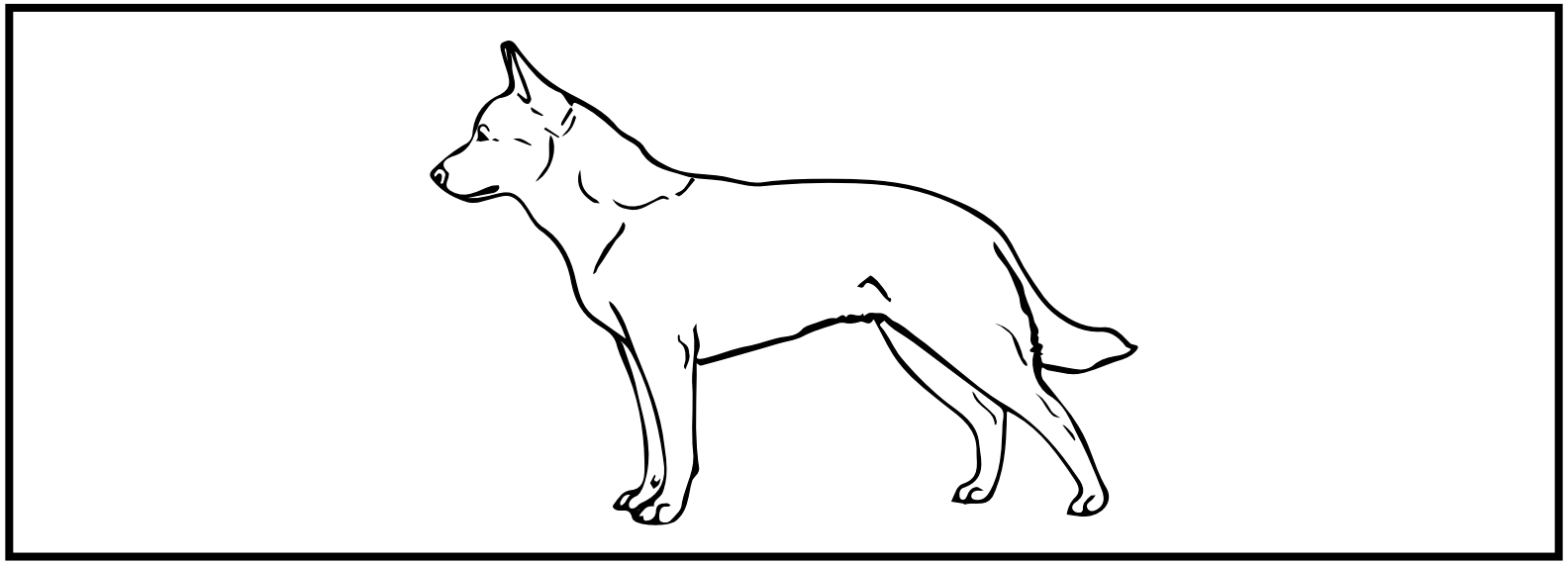

Which keeps the dog warm?

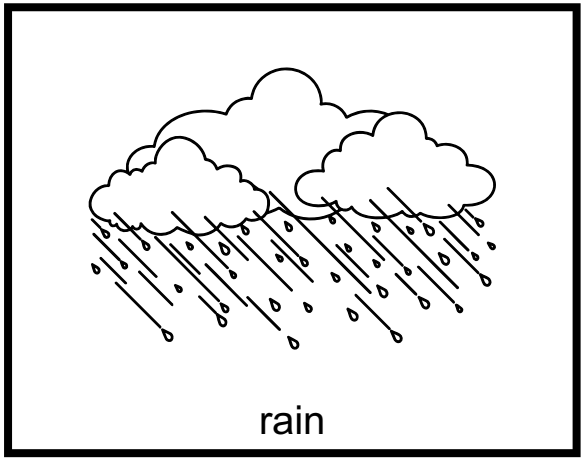

A

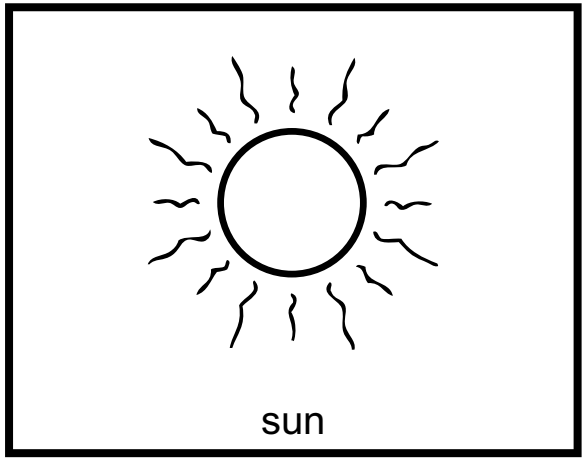

B

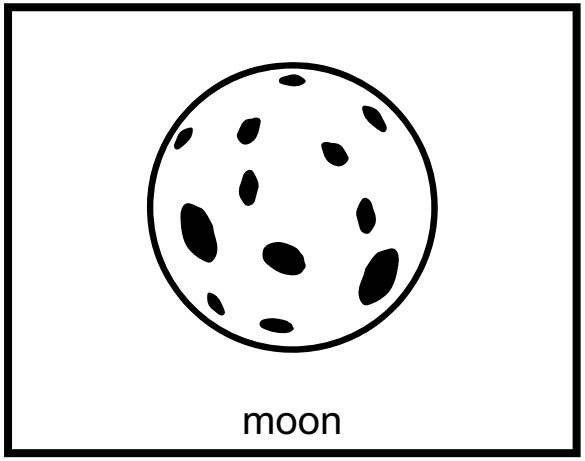

C

Item 6

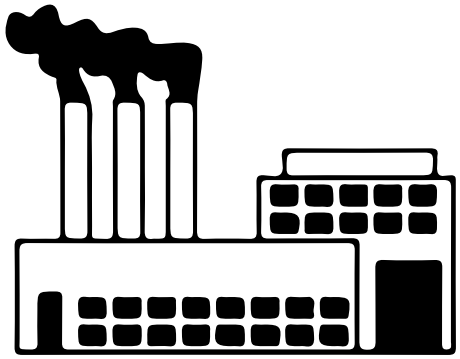

Which pollutes Earth?

factory with smoke

A

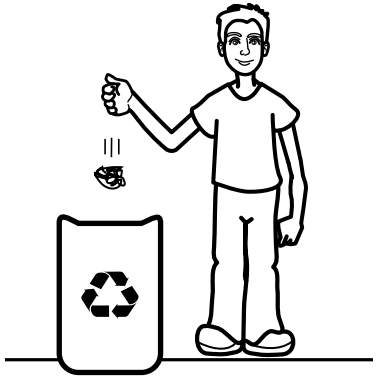

recycle bin

B

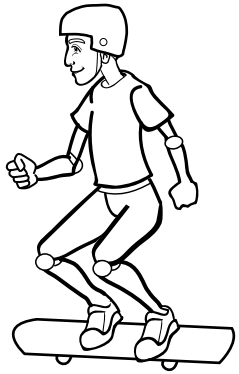

boy on skateboard

C

Item 7

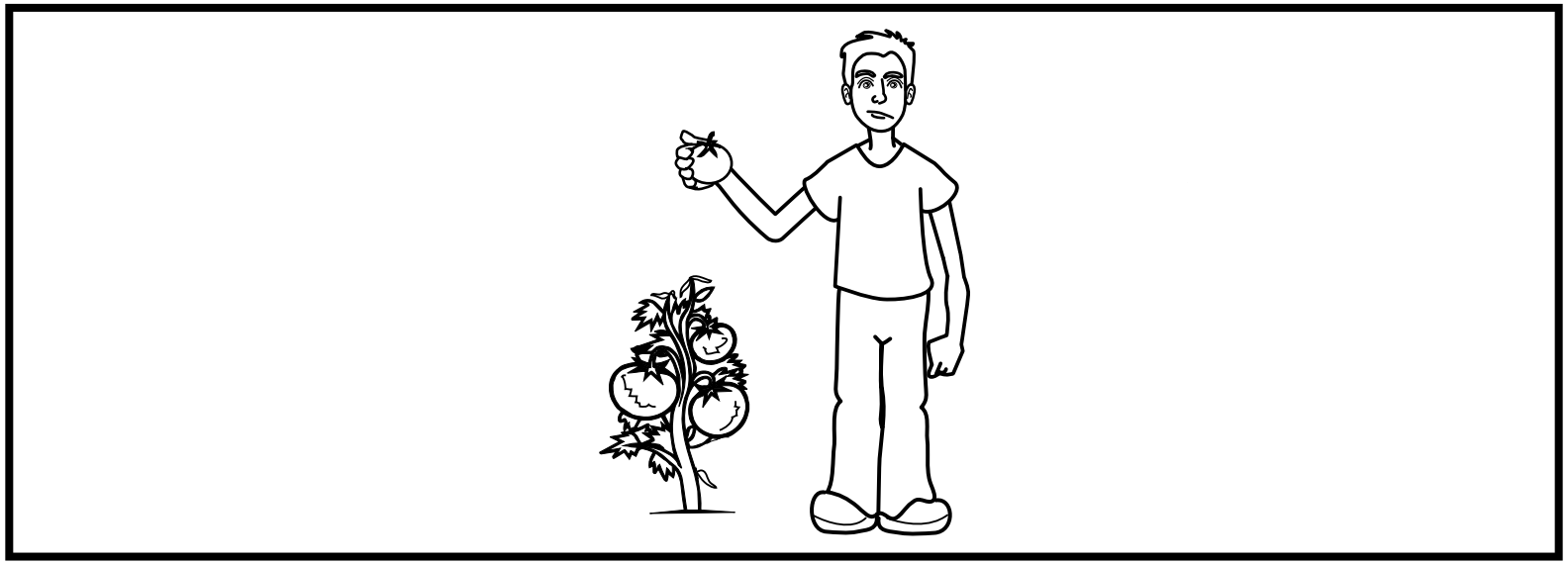

This is a tomato plant. What would help the tomato plant grow?

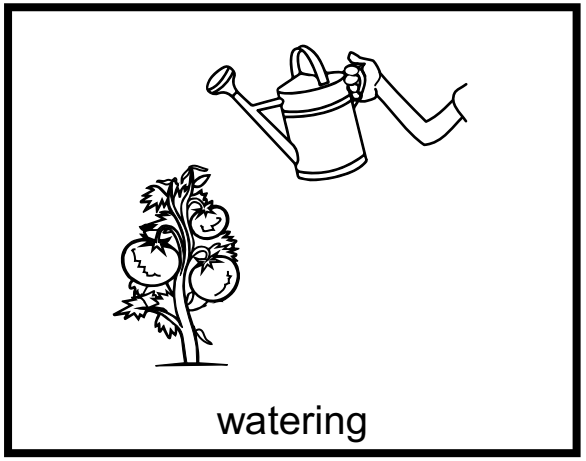

A

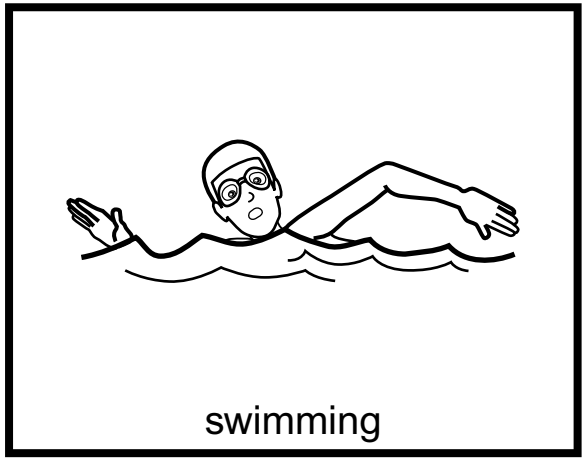

B

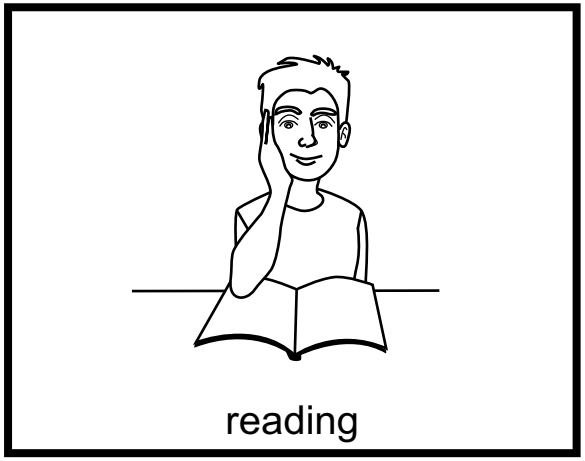

C

Item 8

Which of these objects uses electrical energy?

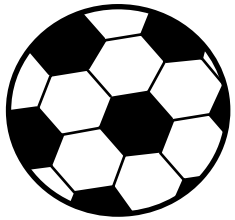

ball

A

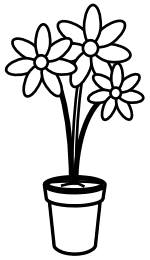

flower

B

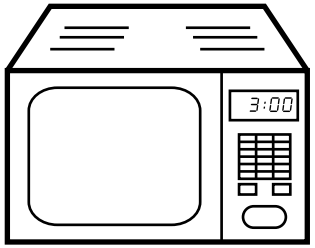

microwave

C

Item 9

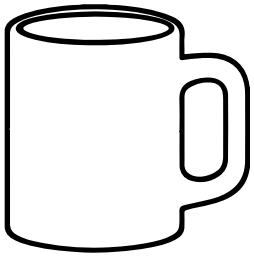

Which object makes the most sound when you use it?

mug

A

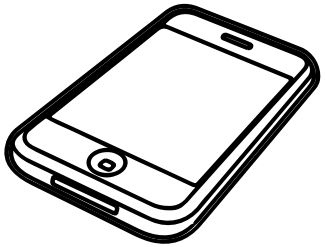

phone

B

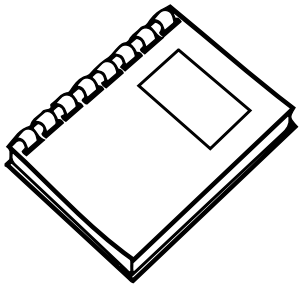

notebook

C

Item 10

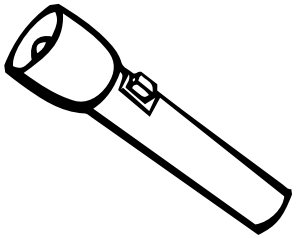

Which object provides energy that helps Sally see at night?

flashlight

A

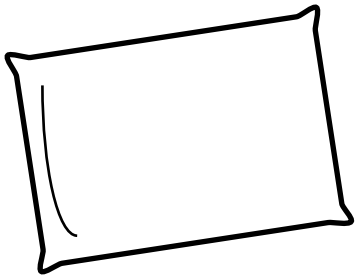

pillow

B

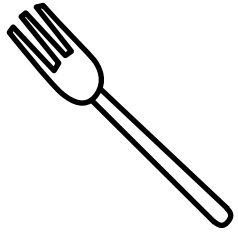

fork

C

Item 11

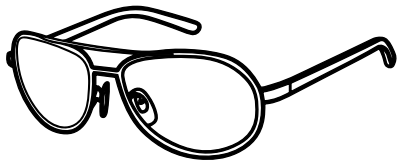

A natural resource is something useful that we find in nature. Which of these is a natural resource?

glasses

A

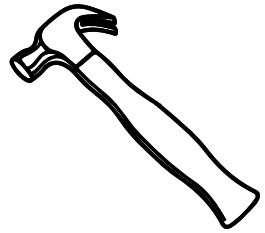

hammer

B

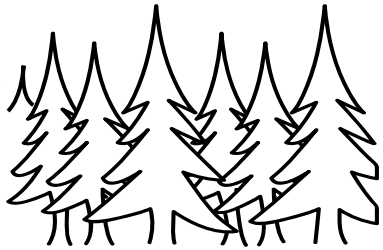

trees

C

Item 12

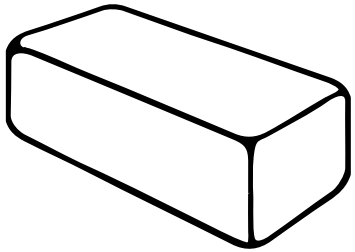

Which object rolls when you push it?

brick

A

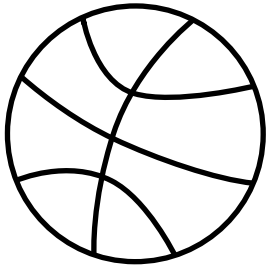

ball

B

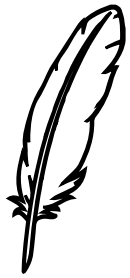

feather

C

1144380 1 2 3 4 5 A B C D E Printed in the USA ISD37084